Ratio of Sides

Fill in the table below to two decimal places.

Label the diagram with respect to the angle (A) given	Sin(A)	$\frac{O}{H}$	Cos(A)	$\frac{A}{H}$	Tan(A)	$\frac{O}{A}$
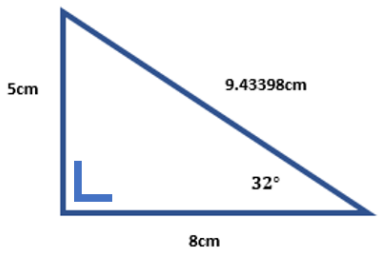						
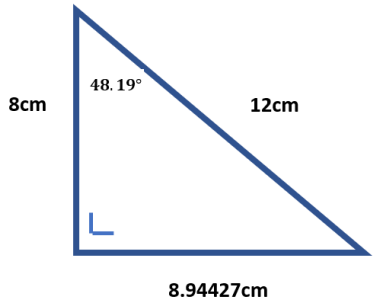						
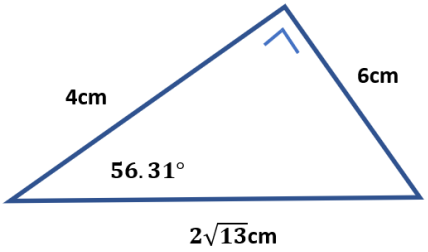						
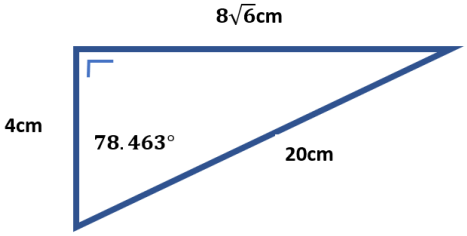						
Summarise the rules we have learned to help us with future problems:						